Explore LEARNING

Mid-Morning MATHS with Bobby Seagull

Ages 7-11

Make and do • Videos • Inspiration • Rainy day activities

MONEY

1 Challenge one

Calculate the total amount of money needed to pay for each group of items.

1

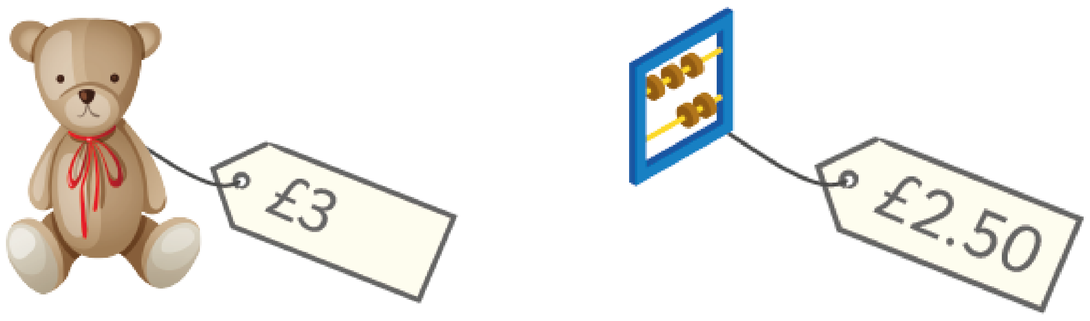

2

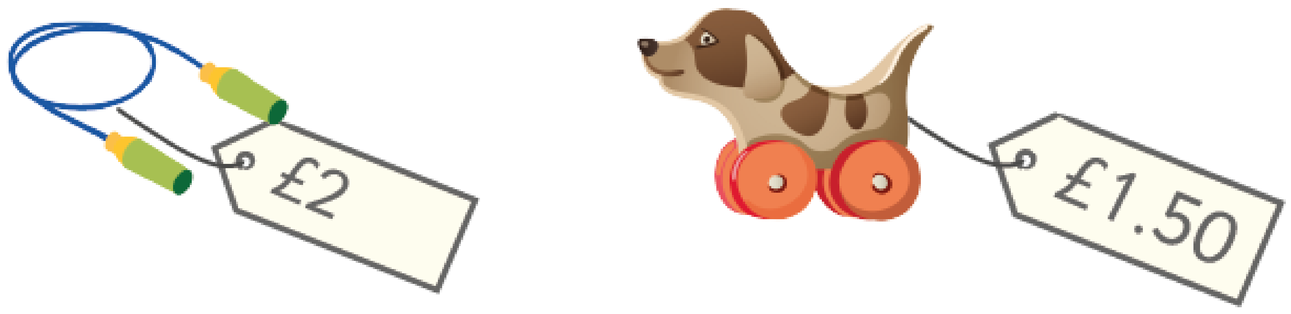

3

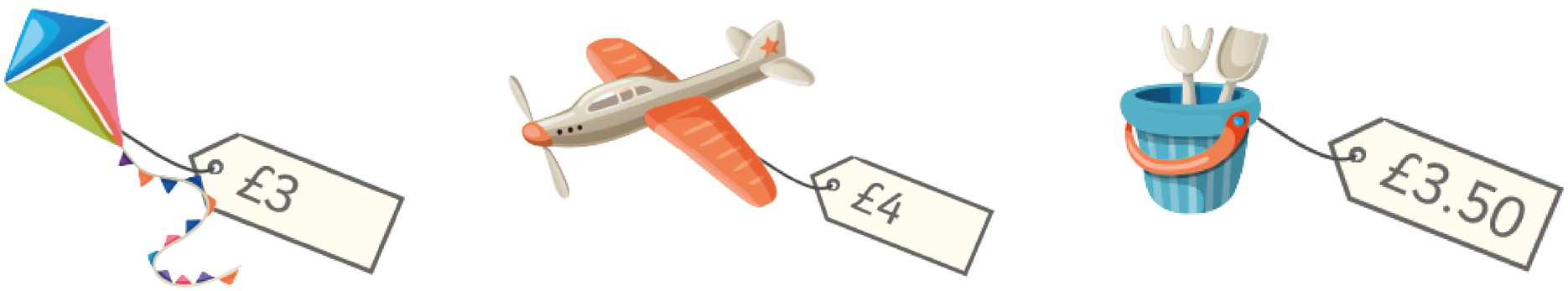

4

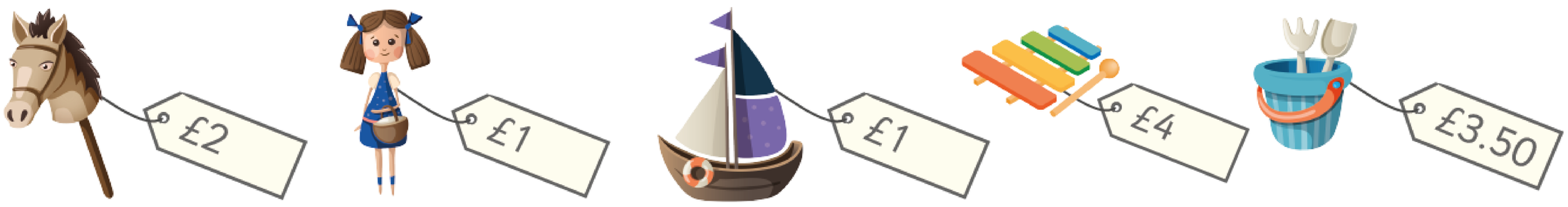

Award-winning maths and English tuition for fearless learners
explorelearning.co.uk

MONEY

2 Challenge two

If you paid for each of the above groups with a £10 note, how much change would you get?

1

2

3

4

3 Challenge three

You have a budget of £100. How many different combinations of items could you buy?

Potential items:

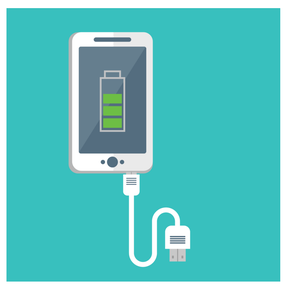

£10

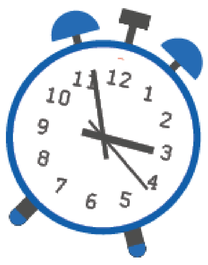

£85

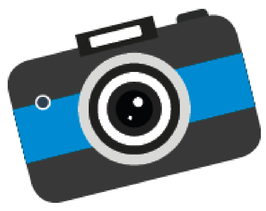

£35

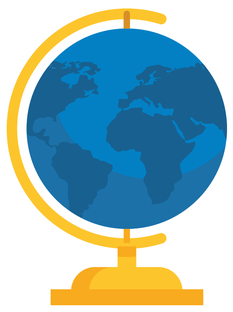

£12

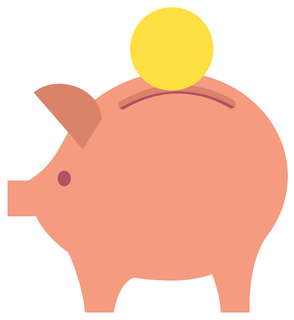

£9

Award-winning maths and English tuition for fearless learners

explorelearning.co.uk