# Counting ducks

1.

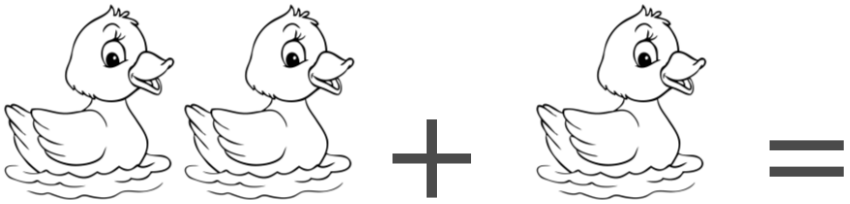

Complete the sum

2.

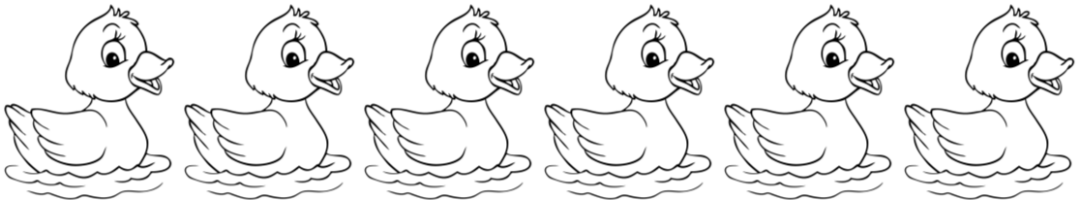

Write in the missing numbers

1 ___ 3 4 ___ 6

3.

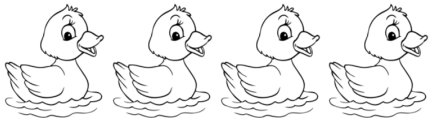

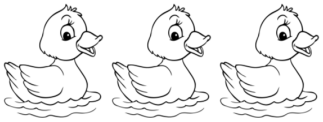

Circle the group that has more ducks

4. How many ducks are there altogether? _____

5.

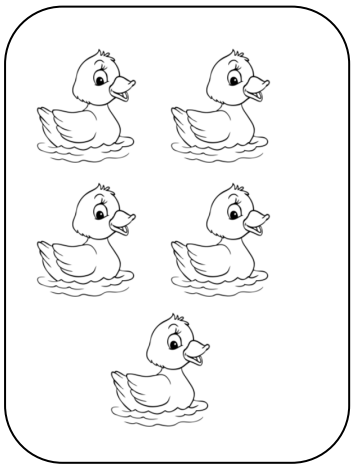

Draw in the box below so that both have the same number of ducks