Name _____

Problem-Solving Strategy

Draw a Picture

What time will it be? Write the ending time. Draw the clock hands for the starting and ending times.

Start	How long?	What time will it be?
1. 10:00 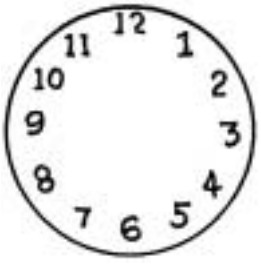	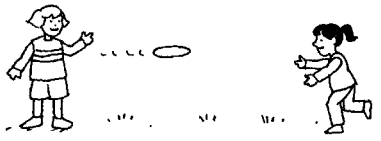 The girls play for 1 hour.	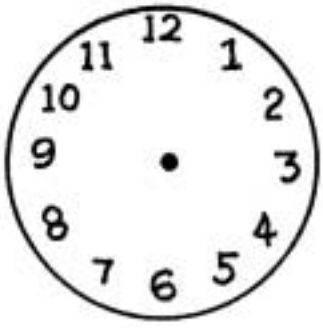
2. 8:00 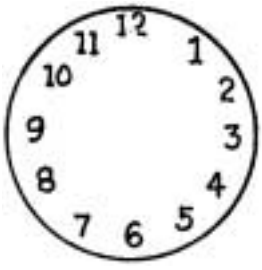	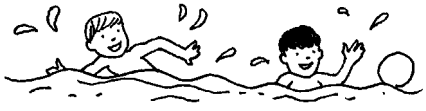 The boys swim for 2 hours.	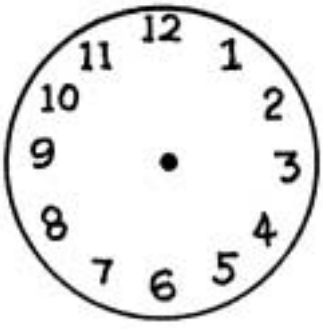
3. 2:30 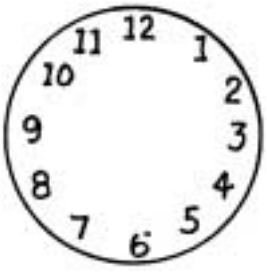	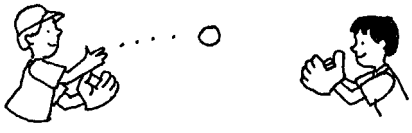 The boys play catch for 30 minutes.	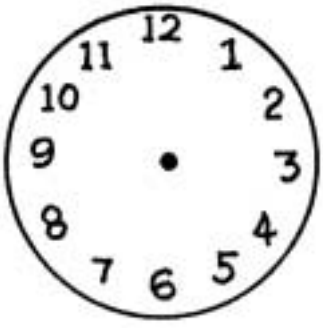

© Scott Foresman