Explore LEARNING

CEM STYLE | PRACTICE PAPER

11 PLUS

11 PLUS & ENTRANCE EXAMS

Premium 11 Plus tuition

Explore Learning © CEM Style Practice Paper

CEM Style 11+ Practice Paper Instructions

This practice paper contains 4 sections, each with 10 questions to answer.

You will complete questions in:

Numerical Reasoning
English
Verbal Reasoning
Non-Verbal Reasoning

The time permitted for each section is given at the start of the section.

Answers should be marked on the answer sheet provided, not on the question paper.
Mark your answers in pencil in the row that has the same number as the test question.
Draw a firm, horizontal line through the rectangle to show your answer.

Example:

1.	[A]	[B]	[C]	[D]	[E]

Read the instructions on how to answer each set of questions carefully.
If you make a mistake, rub it out and put in your new answer.
You should only mark one answer for each question.
You may do rough working on a separate sheet of paper.

Name:

Section A: Numerical Reasoning

8 minutes

Mark your answers on the answer sheet in the row that has the same number as the test question.

1. What is the next number in this sequence?

2, 3, 5, 9, 17, ?

A	B	C	D	E
31	33	34	32	35

2. Noah baked 20 cupcakes on Monday and 18 cupcakes on Tuesday. Each container holds 8 cupcakes. How many containers does Noah need to store all of his cupcakes?

A	B	C	D	E
4	7	3	5	6

3. Find 24% of 400.

A	B	C	D	E
96	84	48	120	102

4.

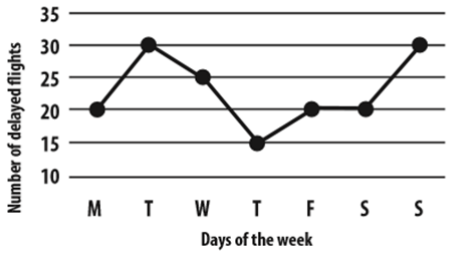

The number of delayed flights at Heathrow airport was recorded over a week. What is the mode number of delayed flights?

A	B	C	D	E
15	30	25	10	20

5. One of the angles in a right-angled triangle is 18°, which of the following is also an angle in the triangle?

A	B	C	D	E
72°	68°	82°	62°	78°

Mark your answers on the answer sheet in the row that has the same number as the test question.

6. Sadia's bus to work leaves at 7:55am. The bus journey takes 37 minutes and it takes her a further 12 minutes to walk from the bus stop to work. What time does she arrive at work?

A	B	C	D	E
8:32am	8:50am	8:48am	8:44am	8:36am

7.

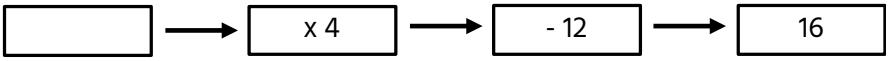

What is the missing number in this function machine?

A	B	C	D	E
7	4	8	3	5

8. What is the missing number in this equivalent fraction?

2/13 = 8/?

A	B	C	D	E
66	32	13	52	16

9.

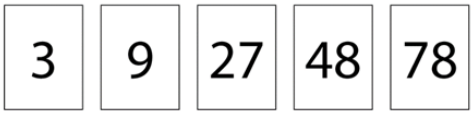

If you choose one of the following cards at random, what is the probability that your card will be a multiple of 9?

A	B	C	D	E
1/3	3/5	2/5	4/5	1/2

10.

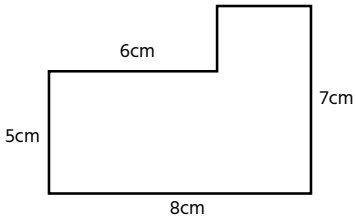

What is the area of this shape?

A	B	C	D	E
30cm²	44cm²	56cm²	86cm²	38cm²

Section B: English

8 minutes

Mark your answers on the answer sheet in the row that has the same number as the test question.

11.	Identify the part of the sentence that contains the proper noun. The most beautiful place I've ever visited is Rome. A B C D E
12.	Identify the part of the sentence that contains the indefinite pronoun. I think everybody had a great time at my birthday party. A B C D E
13.	Identify the part of the sentence that contains the punctuation error. If there is no error, mark N. The coach told the team, "remember to keep communicating." A B C D N
14.	Identify the part of the sentence that contains the punctuation error. If there is no error, mark N. I need to buy carpet, curtains, door handles and paint. A B C D N
15-17.	In the following passage, select the most appropriate word from the options given. Before breakfast on the morning following my adventure I went down the corridor and **15.** A. elaborated B. recognised C. examined the room in which Barrymore had been on the night before. The western window through which he had stared so **16.** A. intently B. sparingly C. partially has, I noticed, one peculiarity above all other windows in the house—it commands the nearest **17.** A. scent B. outlook C. dwelling on to the moor.

Mark your answers on the answer sheet in the row that has the same number as the test question.

Read the extract below and answer the following questions.

We stumbled slowly along in the darkness, with the black loom of the craggy hills around us, and the yellow speck of light burning steadily in front. There is nothing so deceptive as the distance of a light upon a pitch-dark night, and sometimes the glimmer seemed to be far away upon the horizon and sometimes it might have been within a few yards of us. But at last we could see whence it came, and then we knew that we were indeed very close. A guttering candle was stuck in a crevice of the rocks which flanked it on each side so as to keep the wind from it and also to prevent it from being visible, save in the direction of Baskerville Hall. A boulder of granite concealed our approach, and crouching behind it we gazed over it at the signal light. It was strange to see this single candle burning there in the middle of the moor, with no sign of life near it—just the one straight yellow flame and the gleam of the rock on each side of it.

18. Which word is a synonym for the word 'flanked'? (Line 5)

A	B	C	D	E
Adjacent	Surrounded	Signalled	Illuminated	Bombarded

19. Which word describes the surroundings in the passage?

A	B	C	D	E
A cave	A moor	Baskerville Hall	A garden	A street

20. Why is the person with the candle located in a crevice of the rocks?

A	B	C	D	E
So that they can be seen clearly	So that they can meet others there	Because it is near their home	So that they are hidden from sight	Because it's near the boulder

Section C: Verbal Reasoning

6 minutes

Mark your answers on the answer sheet in the row that has the same number as the test question.

In each question below there are two pairs of words. You must select a word from the options beneath that will go equally well with both pairs.

21. (SQUEEZE CRUSH) (JUICE CORDIAL)

A	B	C	D	E
force	press	squash	mash	crowd

22. (STEADY FIRM) (STALL SHED)

A	B	C	D	E
stable	gang	rigid	fast	constant

23. (OVERSEE LEAD) (SEAT PEW)

A	B	C	D	E
manage	stool	base	chair	preside

24. (TRAINER INSTRUCTOR) (BUS MINIBUS)

A	B	C	D	E
camper	coach	tutor	teacher	automobile

25. (PORT QUAY) (HIDE CONCEAL)

A	B	C	D	E
marina	cherish	protect	key	harbour

Mark your answers on the answer sheet in the row that has the same number as the test question.

Each set of words below is a jumbled sentence with one extra word. Identify the superfluous word and mark it on your grid.

26. the love nothing in I fresh air sleeping

A	B	C	D	E
I	nothing	sleeping	love	in

27. I all grumpy baby cried the night

A	B	C	D	E
the	I	grumpy	all	night

28. map they needed dropped a to know the way

A	B	C	D	E
map	needed	they	dropped	to

29. the the fire and saved firefighter the extinguished family arrested

A	B	C	D	E
the	firefighter	extinguished	family	arrested

30. like have a to before going I to bed in bath

A	B	C	D	E
to	in	bed	bath	going

Section D: Non-Verbal Reasoning

6 minutes

Mark your answers on the answer sheet in the row that has the same number as the test question.

31.

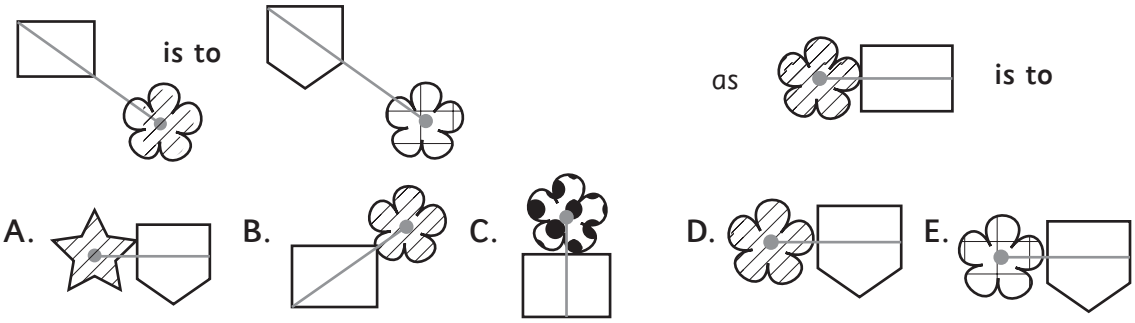

Which symbol completes the second pair in the same way as the first pair?

32.

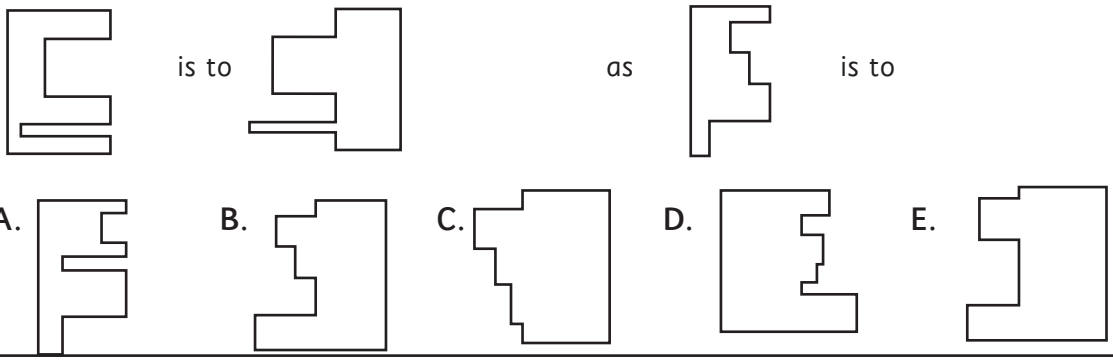

Which symbol completes the second pair in the same way as the first pair?

33.

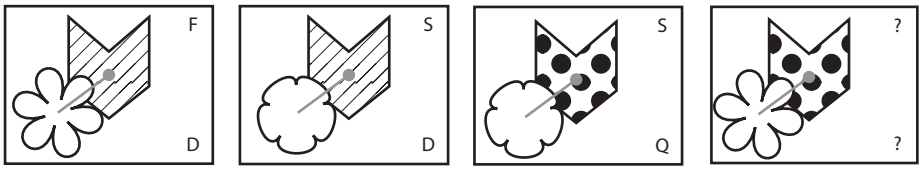

Use the clue symbols letter codes to work out the letter codes to replace the question marks.

A.	B.	C.	D.	E.
F	S	D	F	F
R	Q	F	Q	P

34.

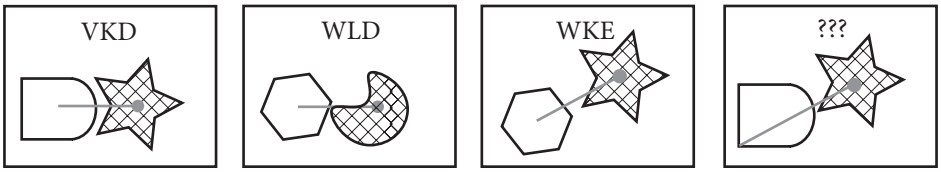

Use the clue symbols letter codes to work out the letter codes to replace the question marks.

A. VKE **B.** WLE **C.** VLD **D.** WKE **E.** VLE

35.

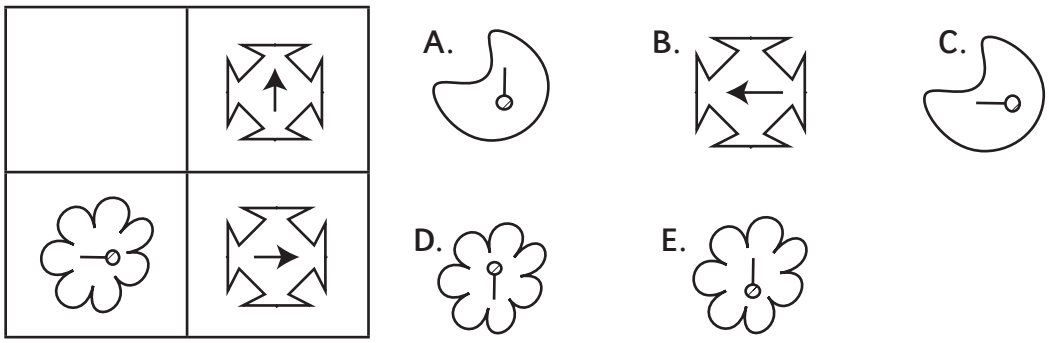

Which symbol is missing from the matrix?

36.

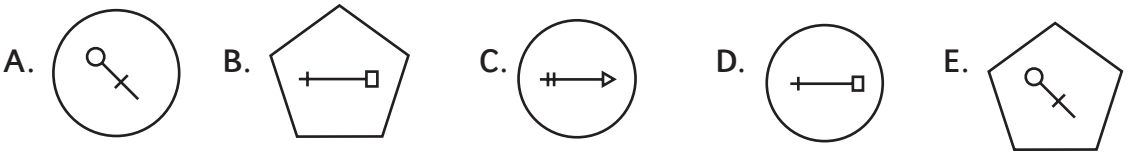

Which symbol is the odd one out?

37.

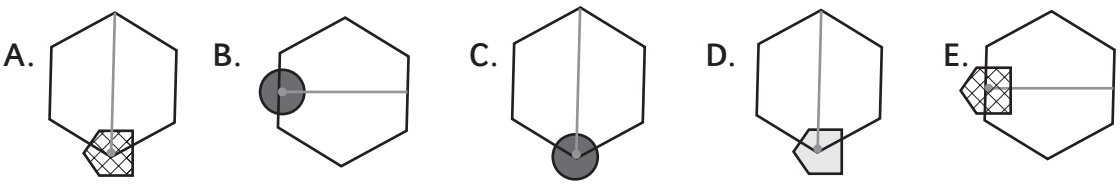

Which symbol is the odd one out?

38.

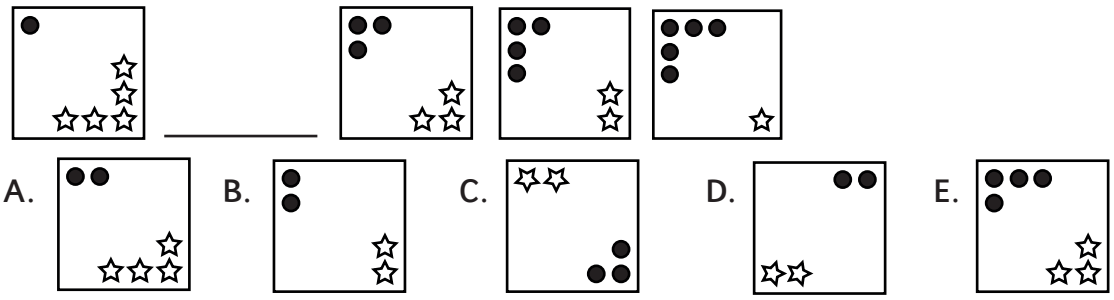

Which symbol completes the series?

39.

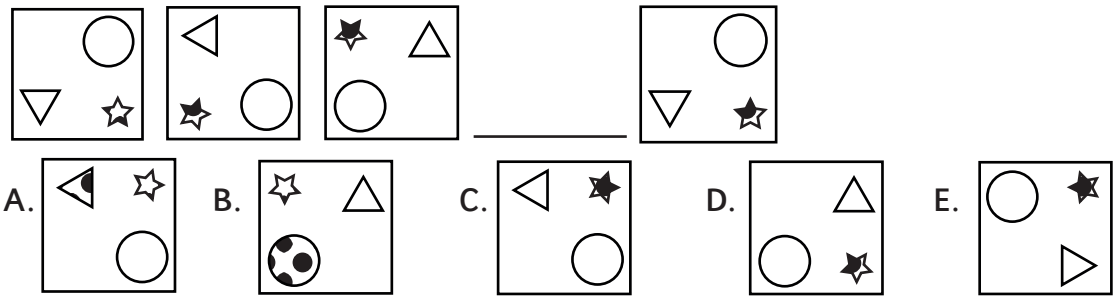

Which symbol completes the series?

40. Which one of the 5 answer symbols is most closely similar to both of the given symbols?

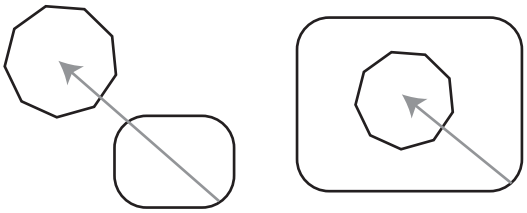

A.

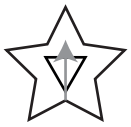

B.

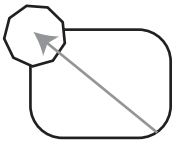

C.

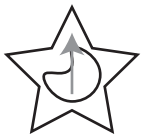

D.

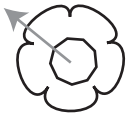

E.

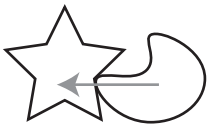

Answer Sheet

In each question below there are two pairs of words. You must select a word from the options beneath that will go equally well with both pairs.

Mark your answers on the answer sheet in the row that has the same number as the test question. Draw a firm, horizontal line through the rectangle to show your answer.

Example:

1.	[A]	[B]	[C]	[D]	[E]

Section A: Numerical Reasoning

1.	[A]	[B]	[C]	[D]	[E]
2.	[A]	[B]	[C]	[D]	[E]
3.	[A]	[B]	[C]	[D]	[E]
4.	[A]	[B]	[C]	[D]	[E]
5.	[A]	[B]	[C]	[D]	[E]
6.	[A]	[B]	[C]	[D]	[E]
7.	[A]	[B]	[C]	[D]	[E]
8.	[A]	[B]	[C]	[D]	[E]
9.	[A]	[B]	[C]	[D]	[E]
10.	[A]	[B]	[C]	[D]	[E]

Section B: English

11.	[A]	[B]	[C]	[D]	[E]
12.	[A]	[B]	[C]	[D]	[E]
13.	[A]	[B]	[C]	[D]	[N]
14.	[A]	[B]	[C]	[D]	[N]
15.	[A]	[B]	[C]		
16.	[A]	[B]	[C]		
17.	[A]	[B]	[C]		
18.	[A]	[B]	[C]	[D]	[E]
19.	[A]	[B]	[C]	[D]	[E]
20.	[A]	[B]	[C]	[D]	[E]

Section C: Verbal Reasoning

21.	[A]	[B]	[C]	[D]	[E]
22.	[A]	[B]	[C]	[D]	[E]
23.	[A]	[B]	[C]	[D]	[E]
24.	[A]	[B]	[C]	[D]	[E]
25.	[A]	[B]	[C]	[D]	[E]
26.	[A]	[B]	[C]	[D]	[E]
27.	[A]	[B]	[C]	[D]	[E]
28.	[A]	[B]	[C]	[D]	[E]
29.	[A]	[B]	[C]	[D]	[E]
30.	[A]	[B]	[C]	[D]	[E]

Section D: Non-Verbal Reasoning

31.	[A]	[B]	[C]	[D]	[E]
32.	[A]	[B]	[C]	[D]	[E]
33.	[A]	[B]	[C]	[D]	[E]
34.	[A]	[B]	[C]	[D]	[E]
35.	[A]	[B]	[C]	[D]	[E]
36.	[A]	[B]	[C]	[D]	[E]
37.	[A]	[B]	[C]	[D]	[E]
38.	[A]	[B]	[C]	[D]	[E]
39.	[A]	[B]	[C]	[D]	[E]
40.	[A]	[B]	[C]	[D]	[E]